Valentine's Day Math

Activities for

PRESCHOOL

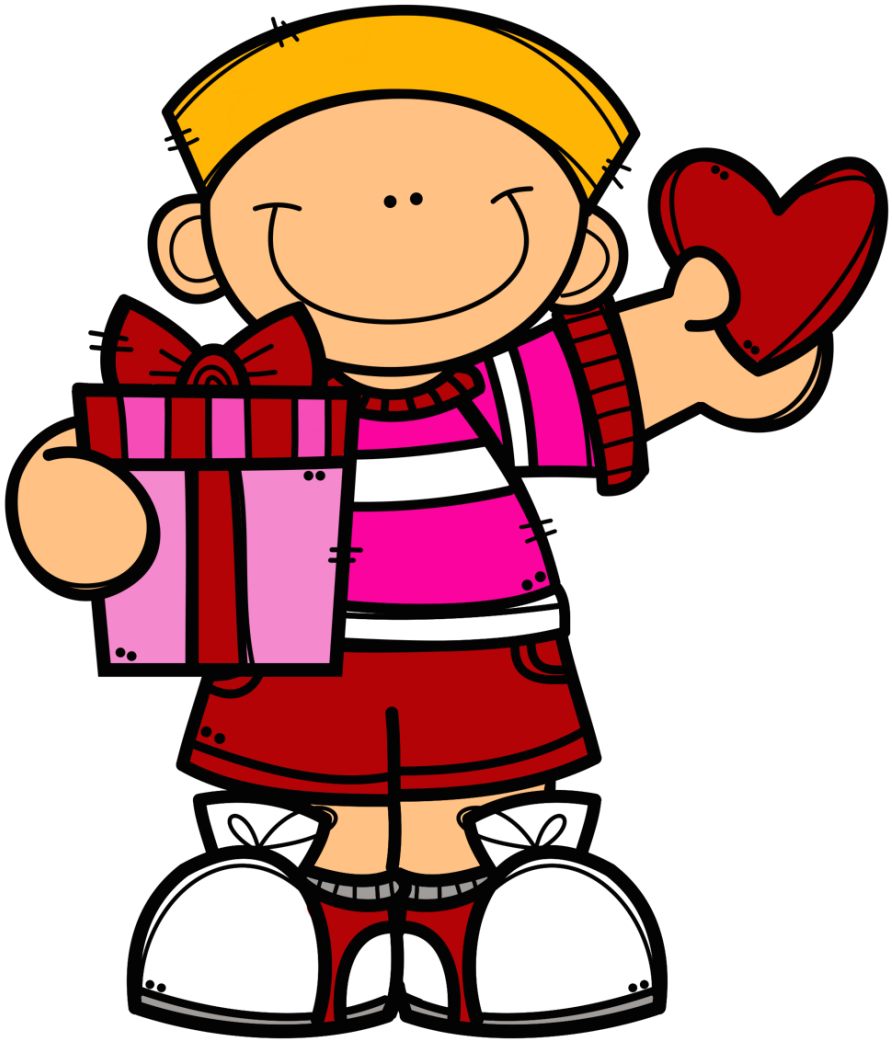

Name: _____

Missing Number

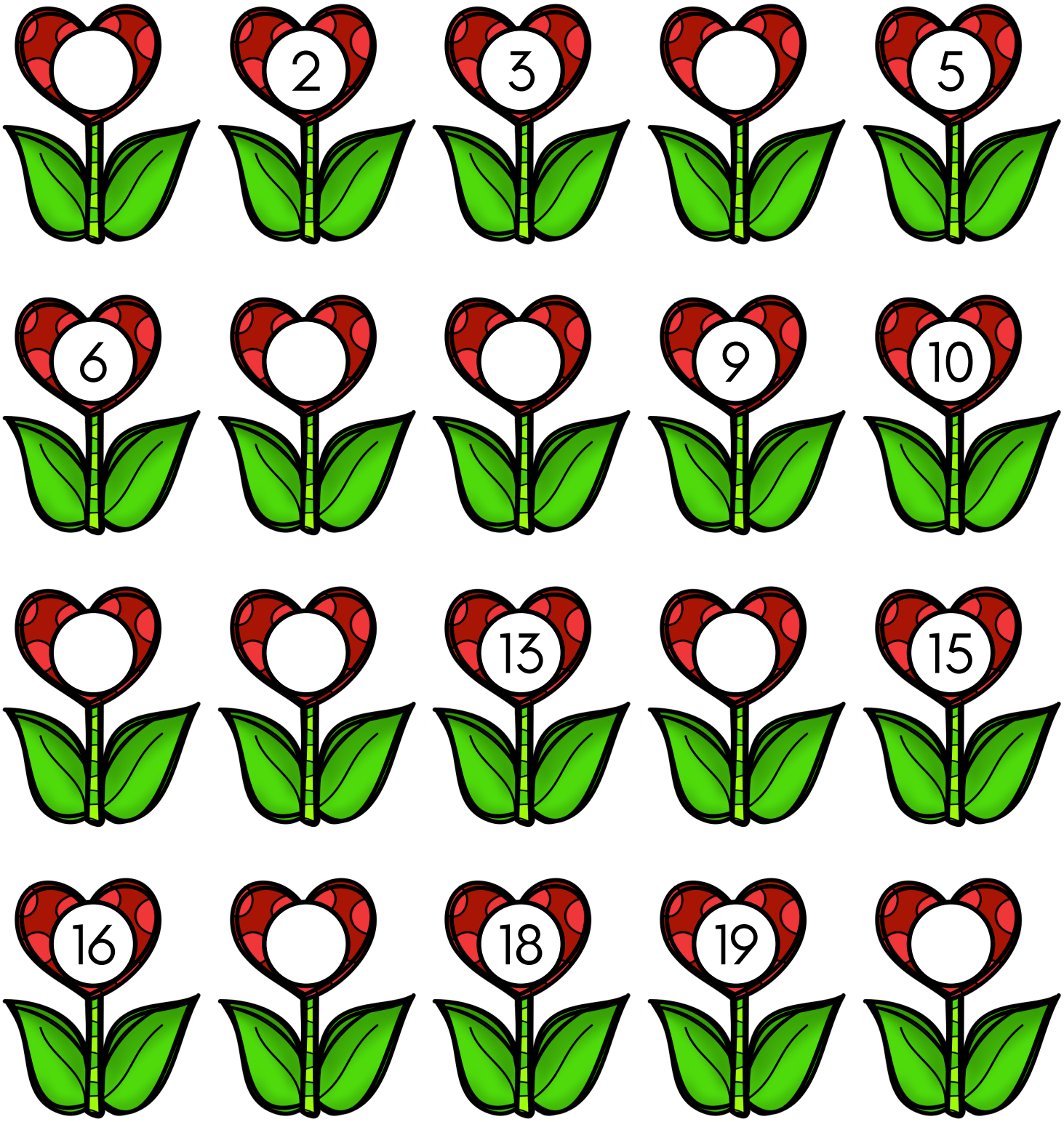

Fill in the missing number in the sequence.

Name: _____

What Comes Next?

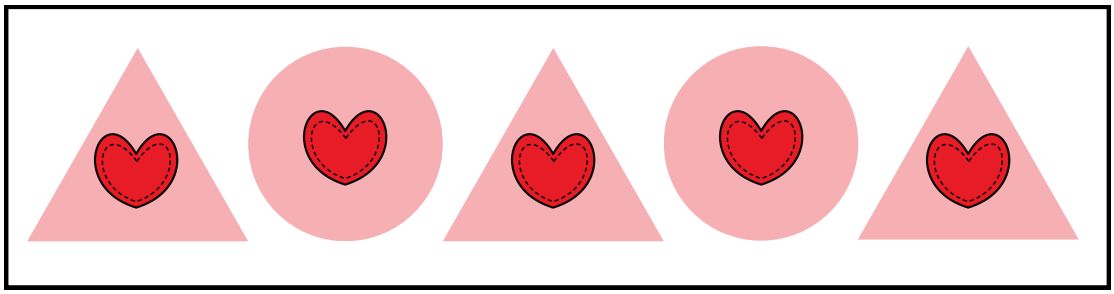

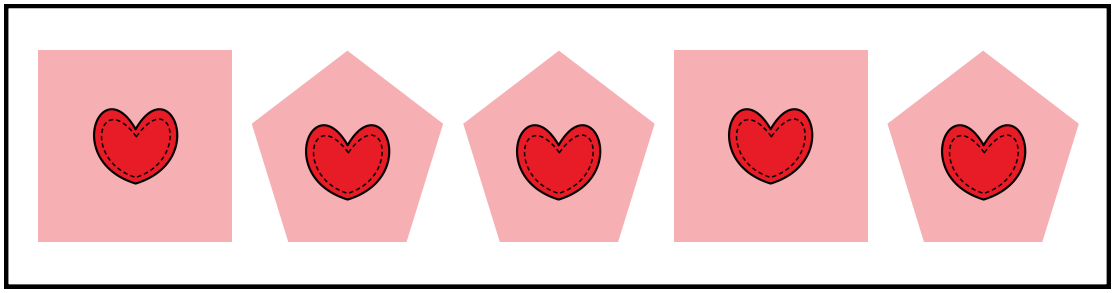

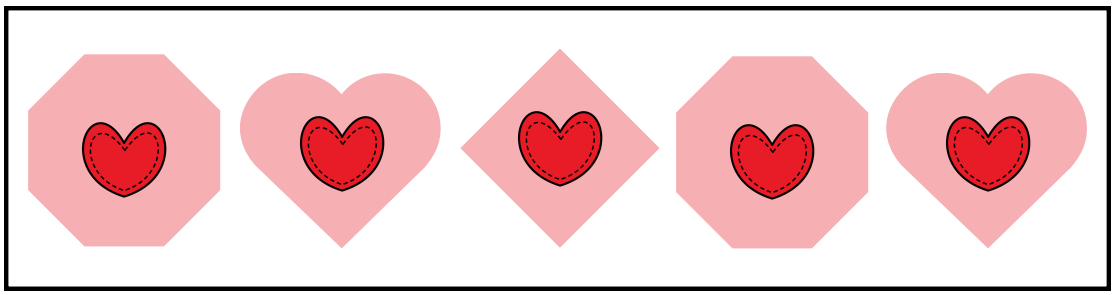

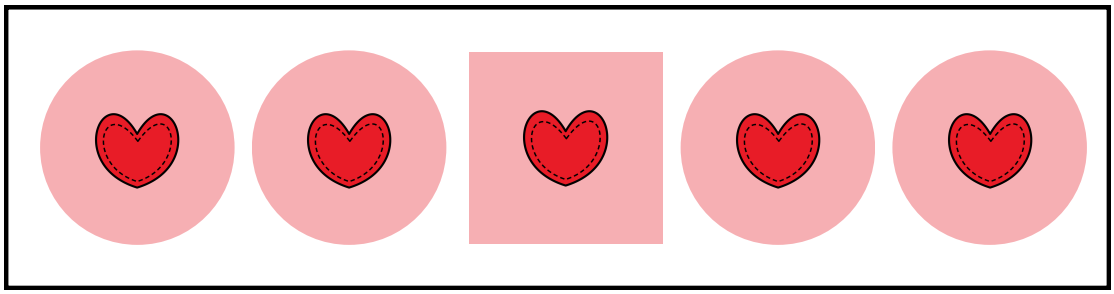

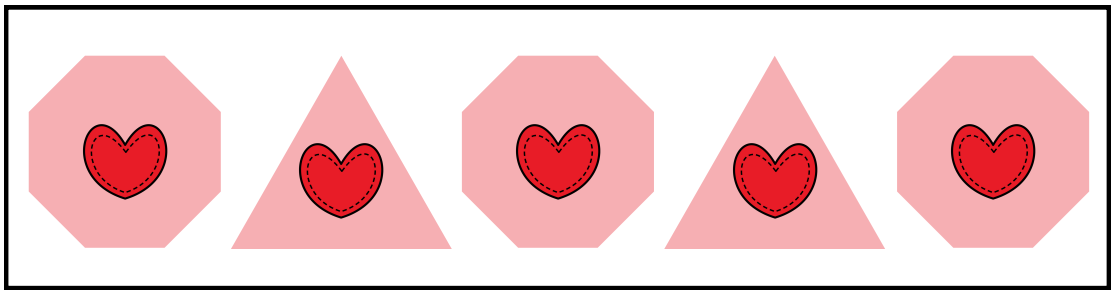

Draw the shape that comes next to the pattern.

Name: _____

Big or Small?

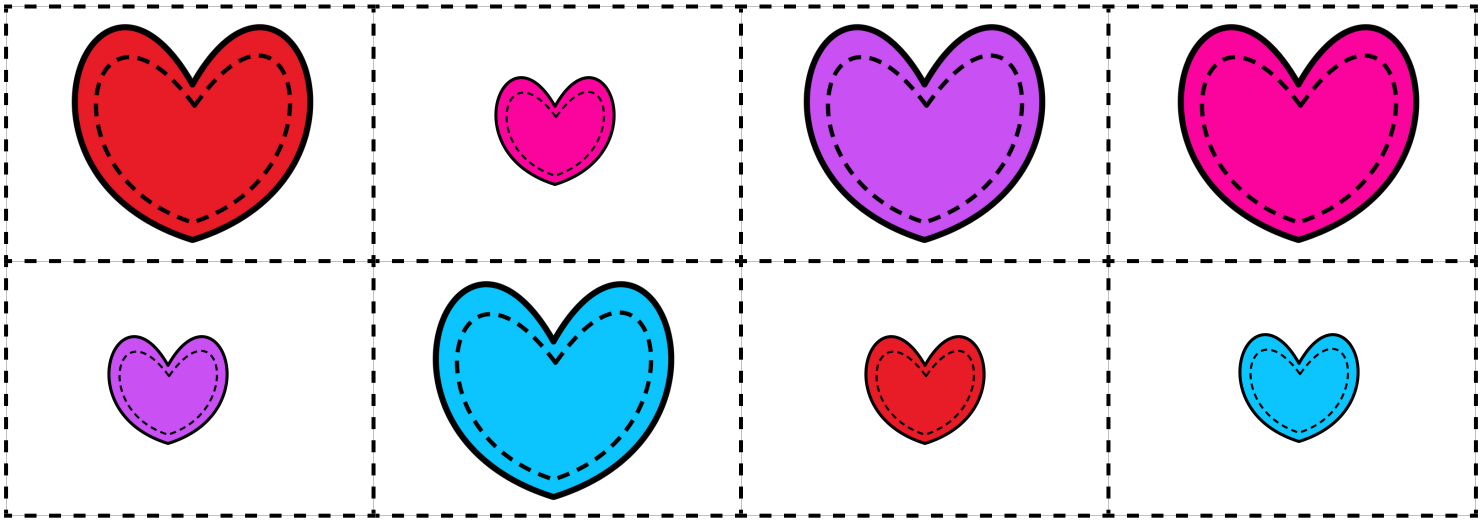

Cut out and paste the hearts into the correct column.

BIG	SMALL

Name: _____

Spot the Difference

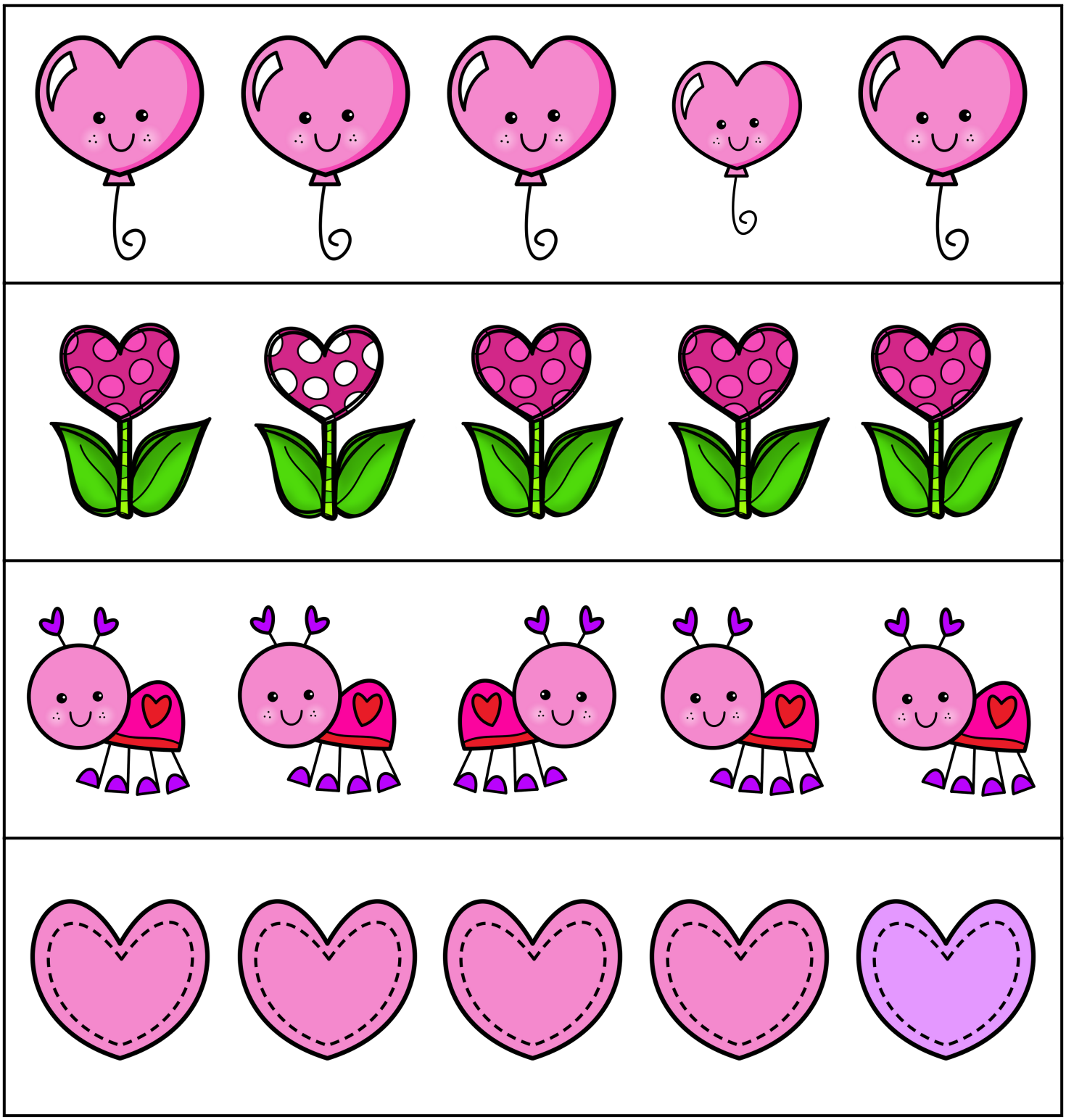

Cross out (X) the object that is different.

Name: _____

Matching Shapes

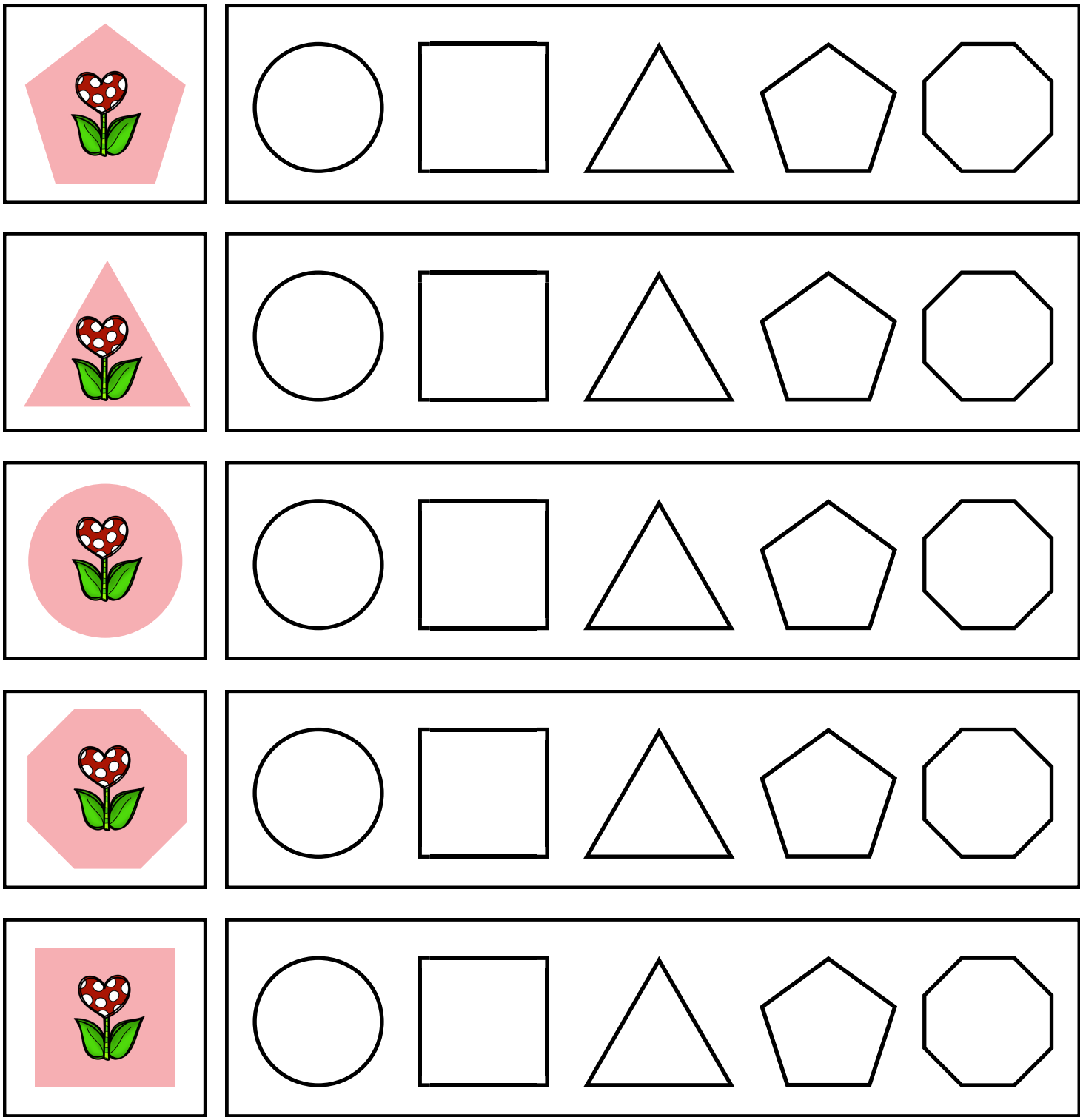

Color the shape that matches the shape in the first box.

Name: _____

Before and After

Write the numbers that come before
and after the number in the middle.

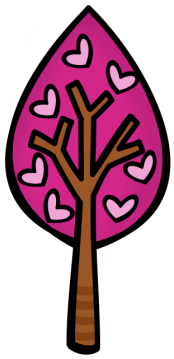

6

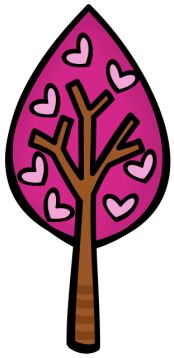

3

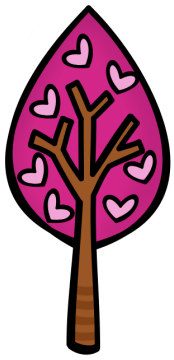

8

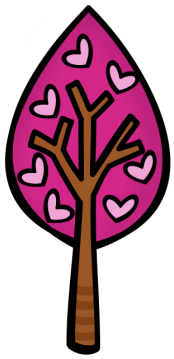

5

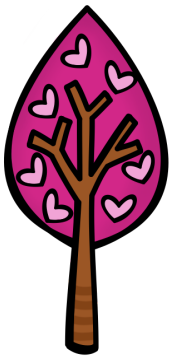

7

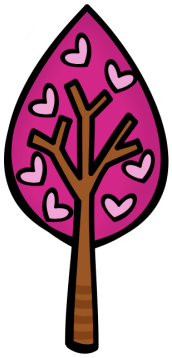

9

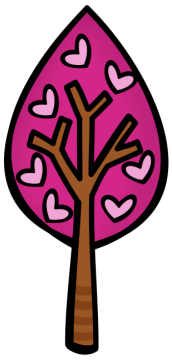

2

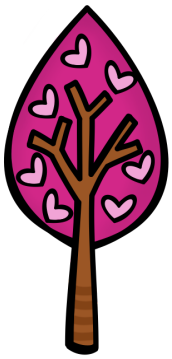

4

Name: _____

Count and Match

Draw a line to match the number symbol with the correct number of objects.

8	•	• 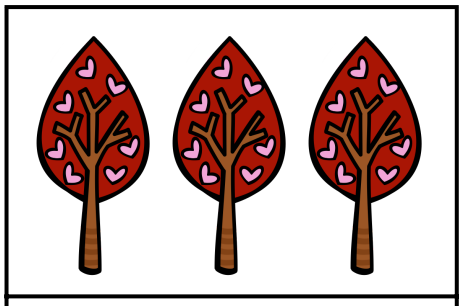
3	•	• 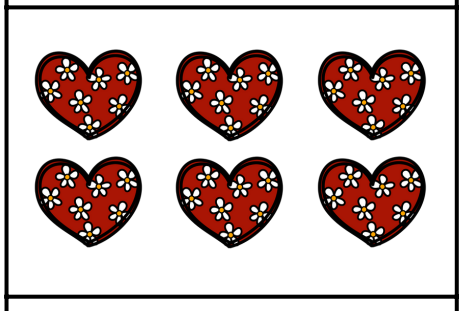
7	•	• 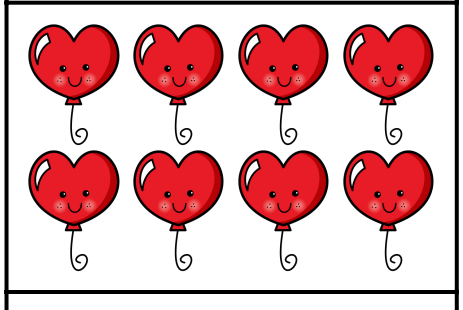
5	•	• 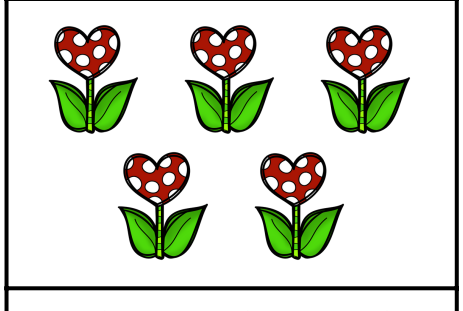
6	•	• 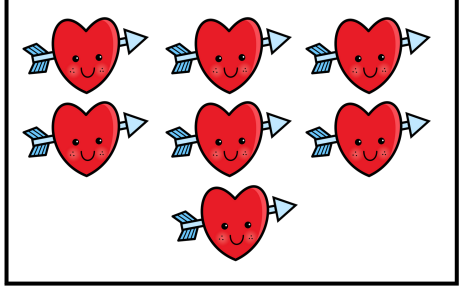

Name: _____

Count and Color

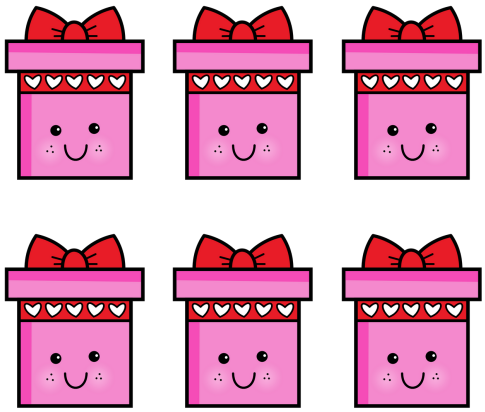

Count the objects and color the correct number.

4

5

6

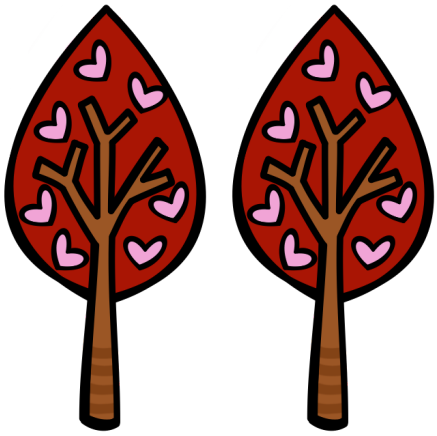

1

2

3

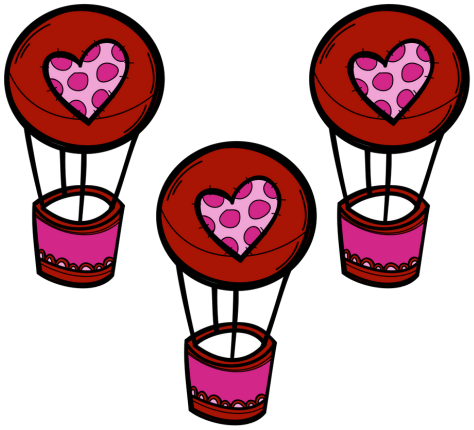

3

4

5

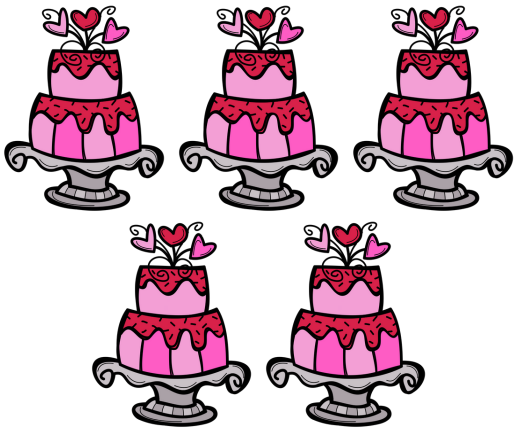

5

6

7

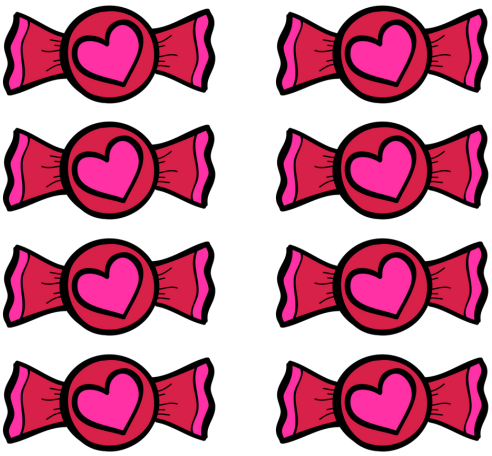

8

9

10

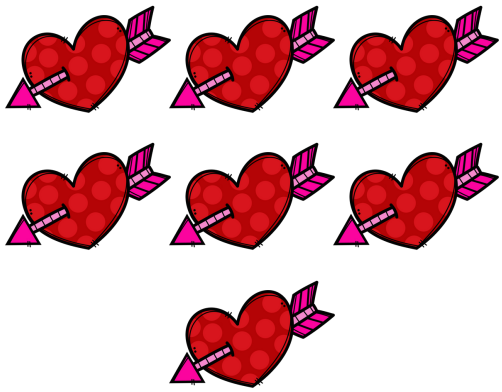

6

7

8

Name: _____

Tens Frames

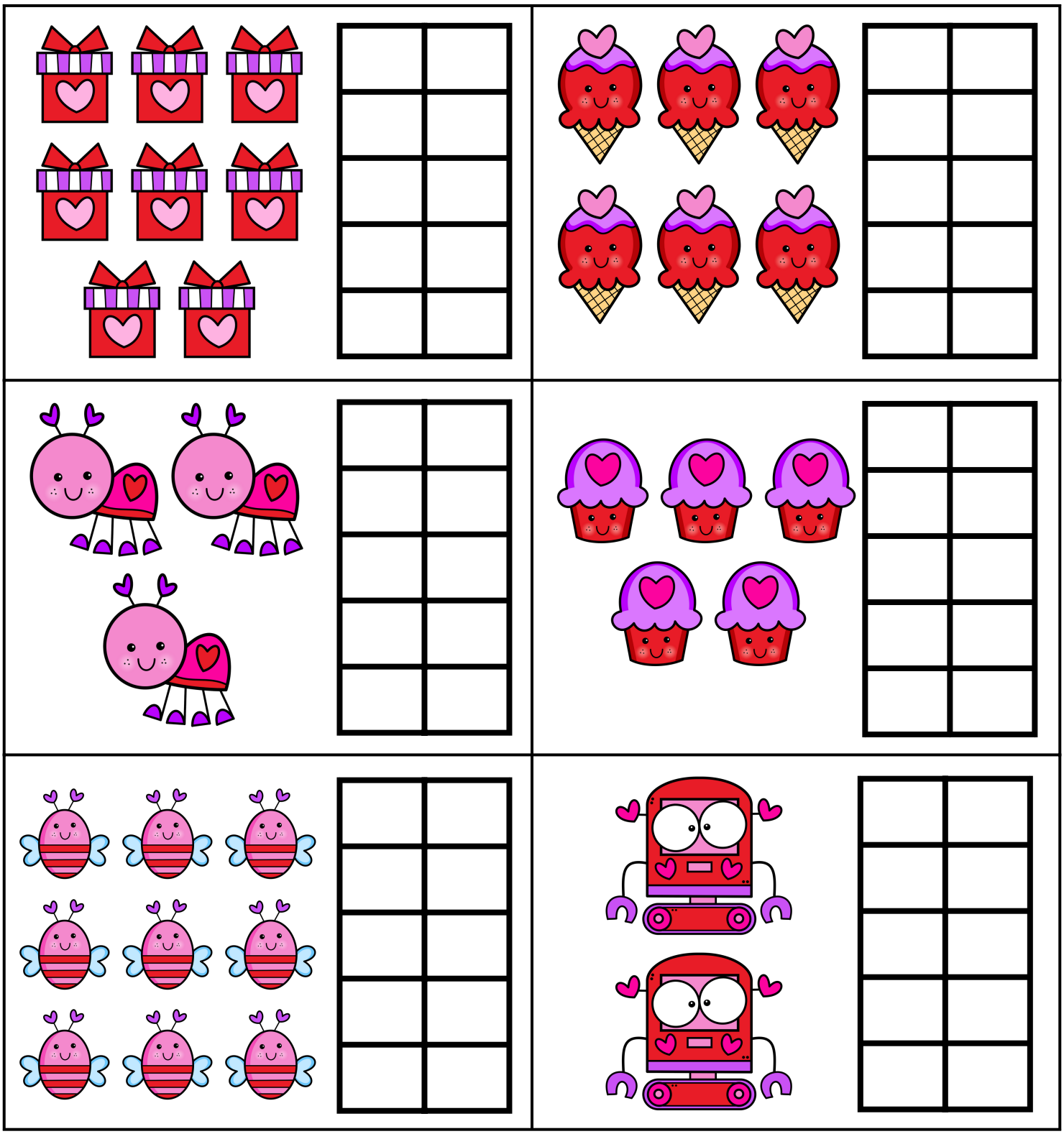

Color the tens frames to match the number of objects.

Name: _____

Addition

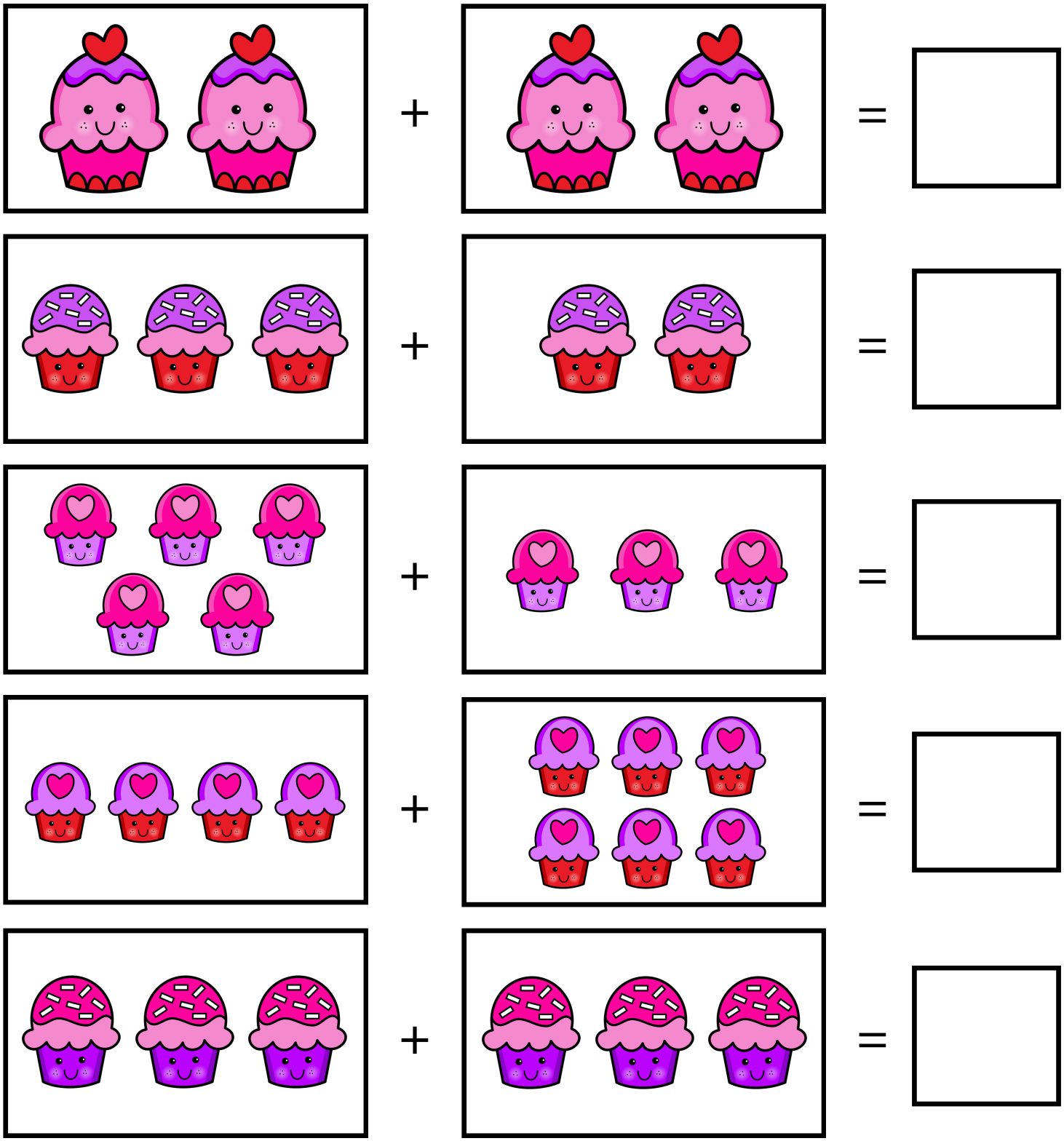

Write the correct answer in the box.

Name: _____

Subtraction

Write the correct answer in the box.

8 - 6 = ☐	7 - 7 = ☐
5 - 2 = ☐	9 - 5 = ☐
10 - 5 = ☐	3 - 2 = ☐
7 - 1 = ☐	8 - 4 = ☐

Name: _____

I Spy Heart

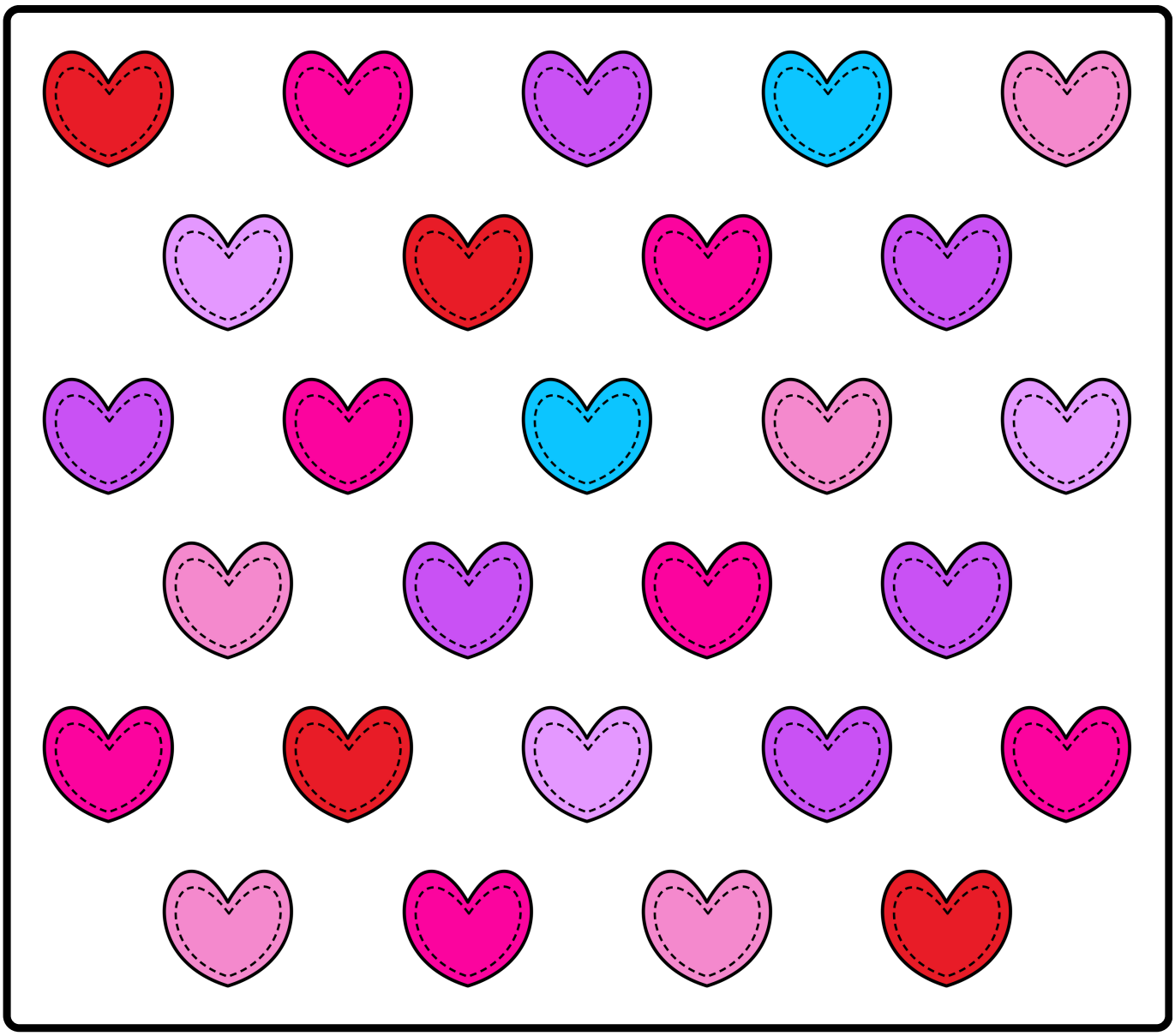

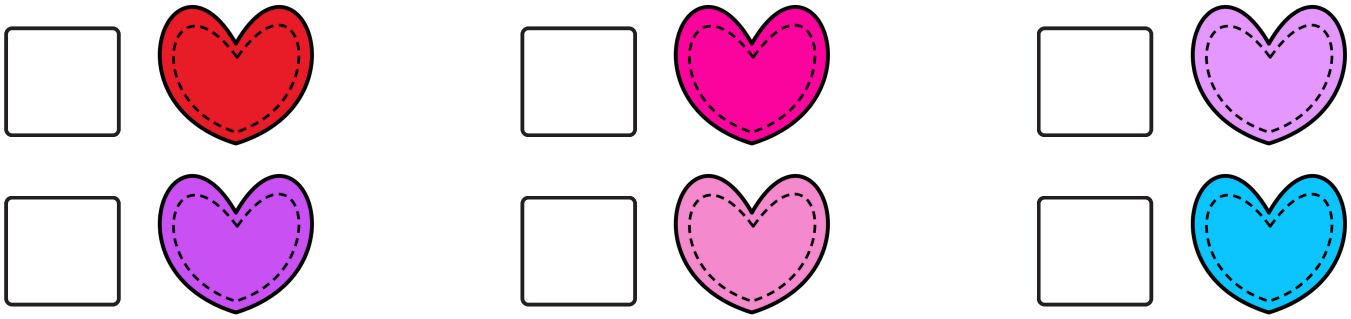

Count and write your answers in the chart below.

Name: _____

Count and Color

Color the hearts based on the given numbers

6	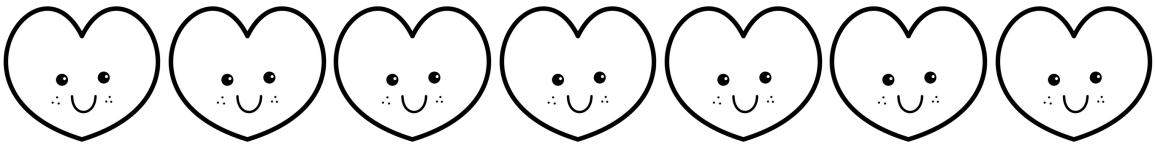
4	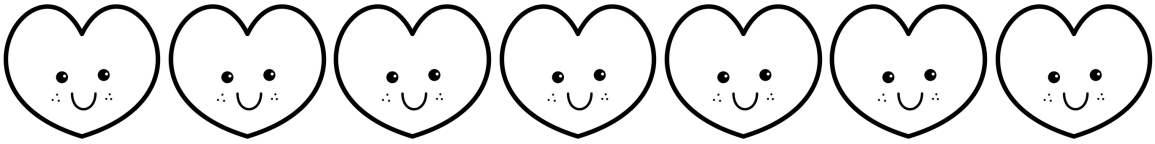
7	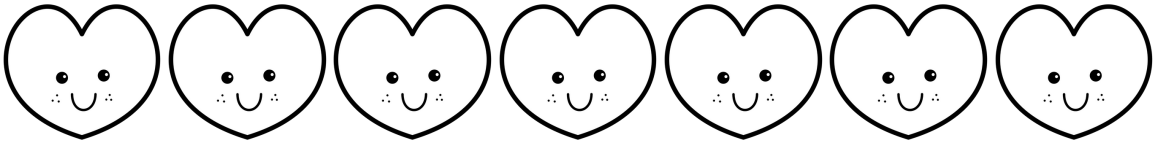
5	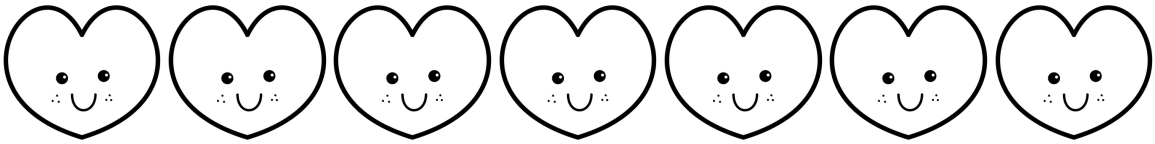
3	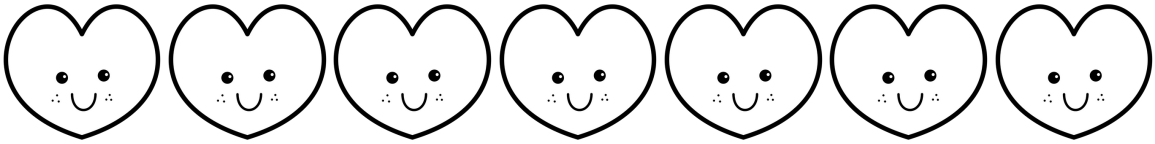

Name: _____

Comparing Numbers

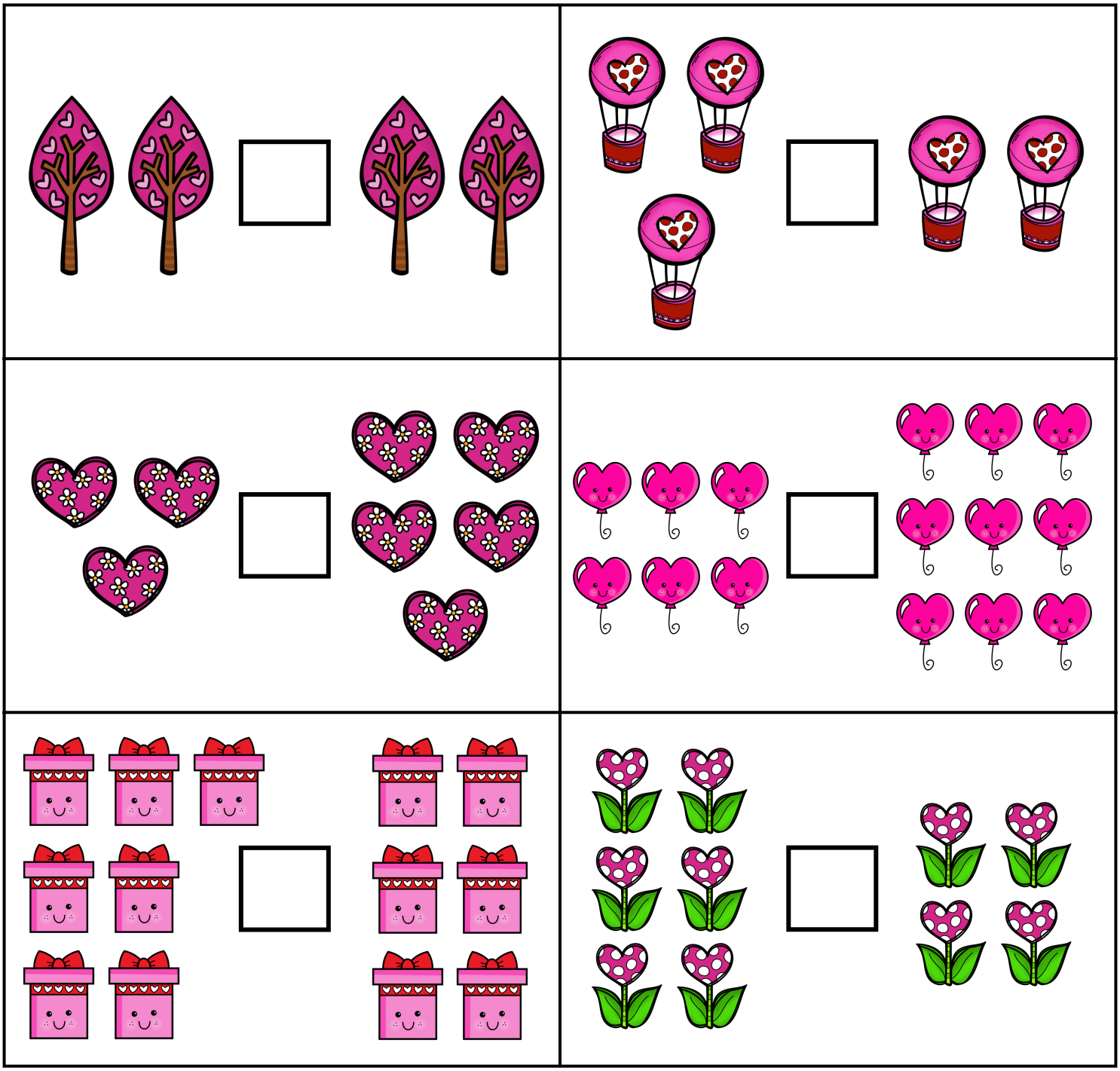

Draw a greater than, less than or equal symbol to complete the number statement.

< = >

Name: _____

Let's Measure!

Color and count the correct number of blocks to show how tall the food is.

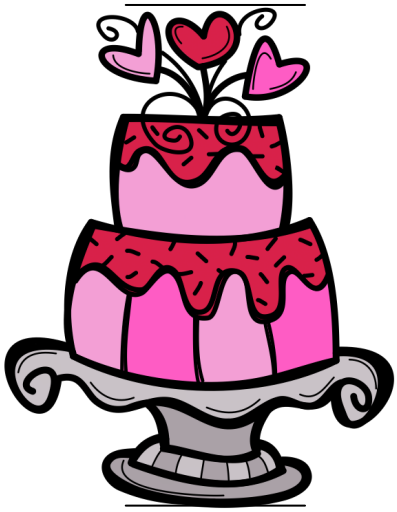

The cake is _____ blocks tall.

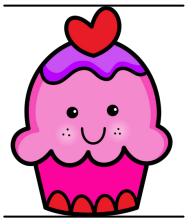

The cupcake is _____ blocks tall.

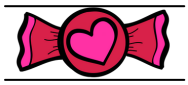

The candy is _____ blocks tall.

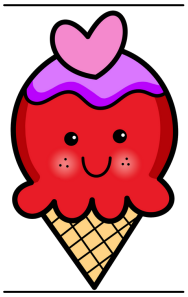

The ice cream is _____ blocks tall.

Name: _____

Telling Time

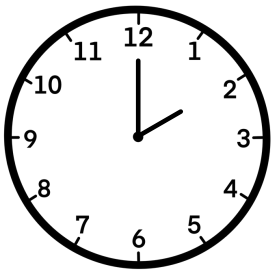

Color the heart that shows the correct time.

1:00

2:00

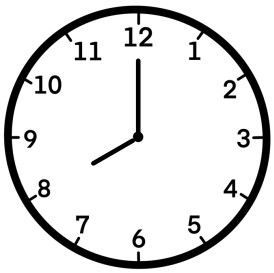

8:00

7:00

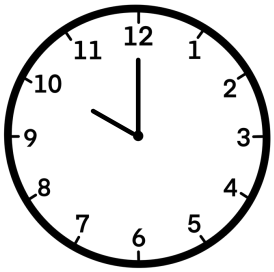

10:00

11:00

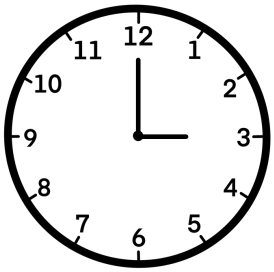

3:00

2:00

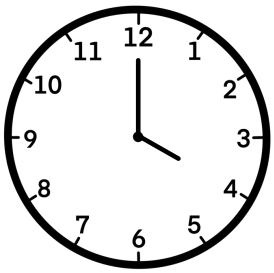

5:00

4:00

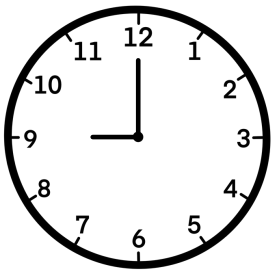

8:00

9:00

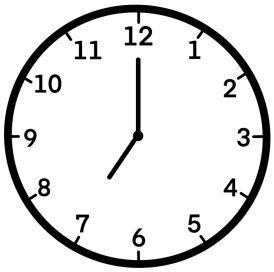

6:00

7:00

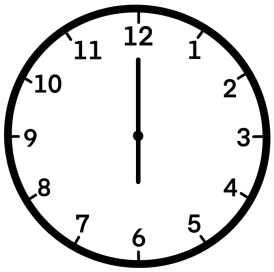

6:00

12:00

Name: _____

Color by Size

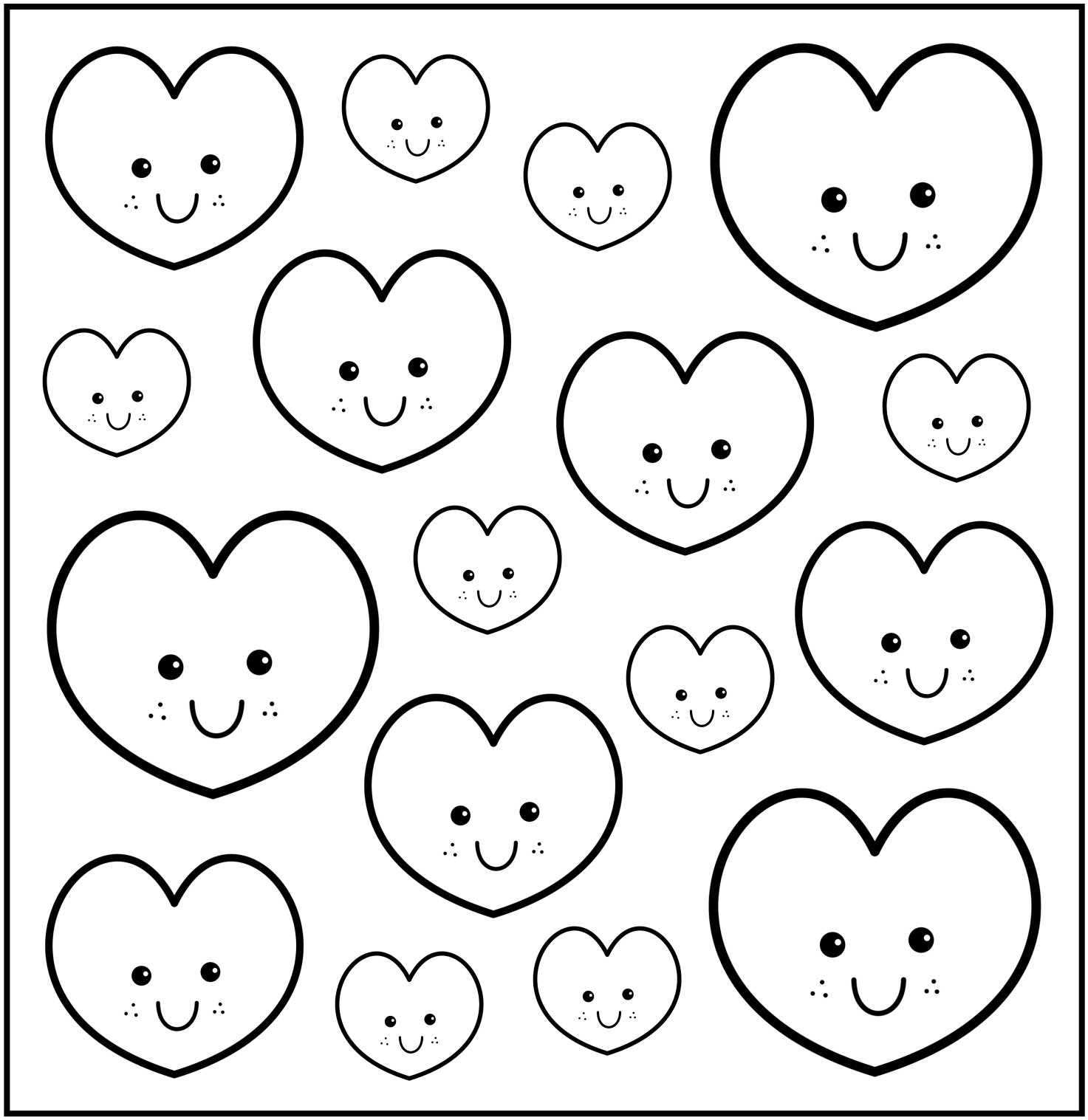

Color the small hearts with purple, the medium with pink, and the big with red.

Name: _____

Count and Trace

Count the objects and trace the number words.

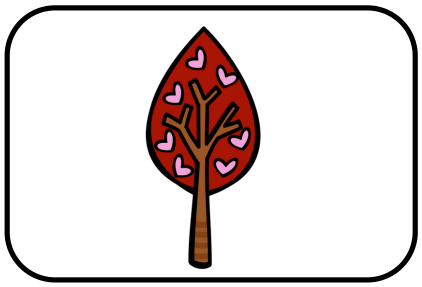

one

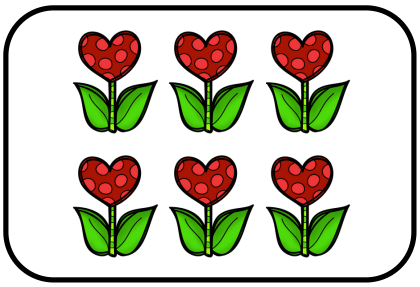

six

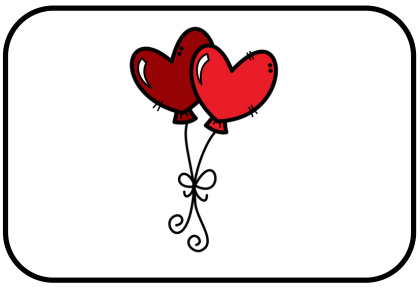

two

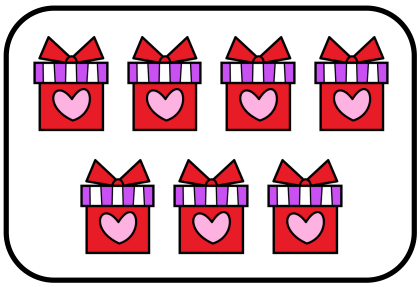

seven

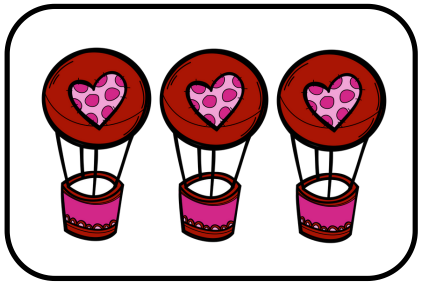

three

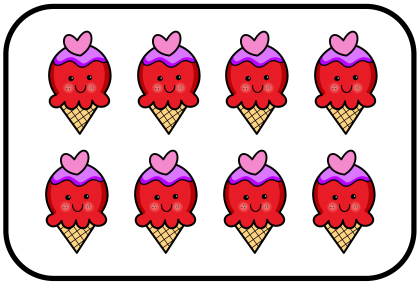

eight

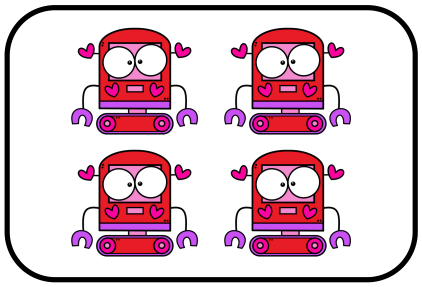

four

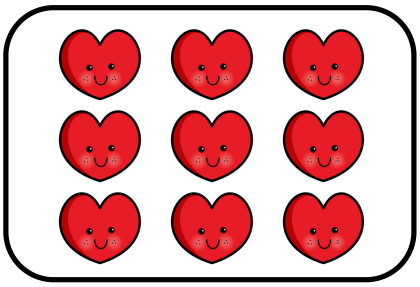

nine

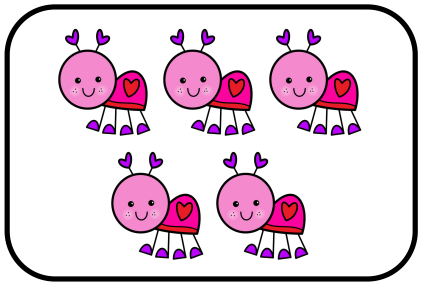

five

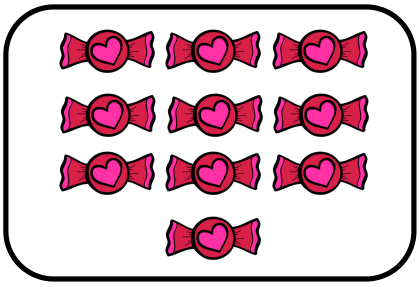

ten

Name: _____

Part or Whole

Color the heart if the picture shows a part or a whole.

Part Whole 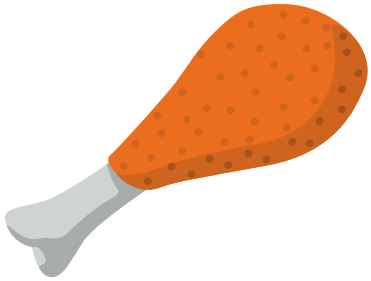	Part Whole 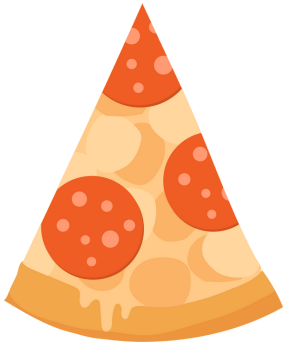
Part Whole 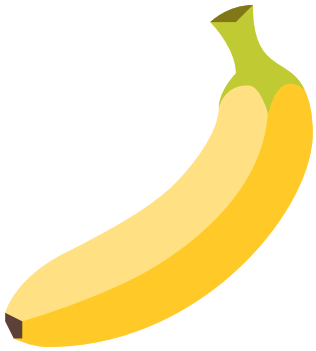	Part Whole 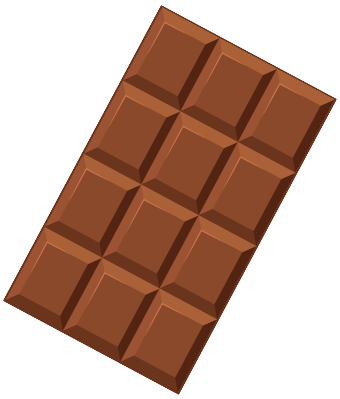
Part Whole 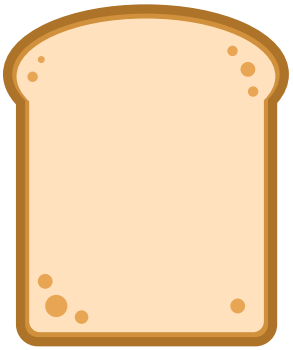	Part Whole 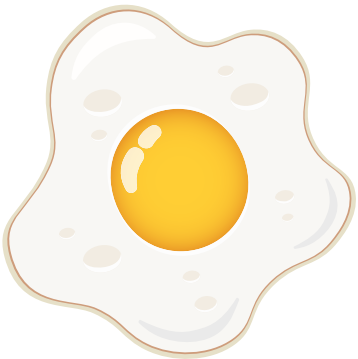

Name: _____

Money Match

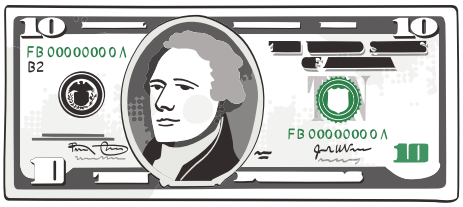

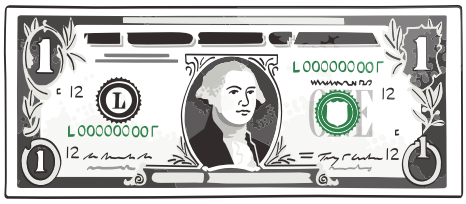

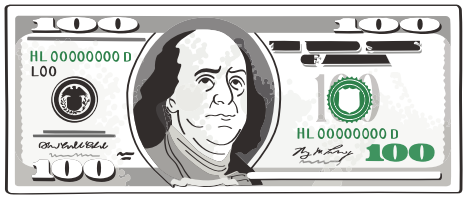

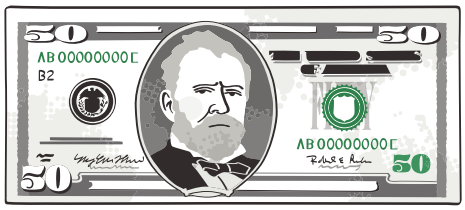

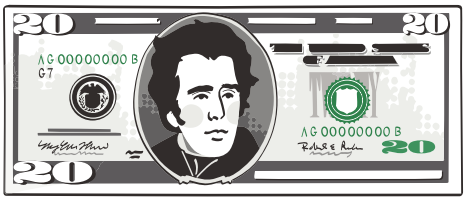

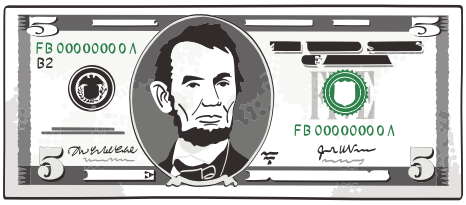

Match each amount of bills with the correct amount of money.

- $50
- $20
- $1
- $5
- $10
- $100

Terms and Conditions of Use

This file is for personal, classroom, or public library use only. By using this re-source, you agree that you will not copy or reproduce the files except for yourown personal, non-commercial use.

You May...

- Print as many copies as you would like to use in your own classroom, home, or public library.
- Share the link to this product with friends, family, and colleagues

You May Not...

- Claim the files as your own.
- Alter the files in any way.
- Sell or in anyway profit from the files.
- Print the files and then sell the printed copies to others.
- Store or distribute the files on any other website or another location where others are able to electronically retrieve them(for example: Amazon Inspire, Dropbox,4Shared, Media fire, Facebook groups and forums, etc.)

Clip art created by:

CREATIVE Clips